SOF CELEBRATING 25 Years of INSPIRING YOUNG MINDS

# IGKO

## SOF INTERNATIONAL GENERAL KNOWLEDGE OLYMPIAD 2023-24

CLASS 5

QUESTION PAPER SET B

**DO NOT OPEN THIS BOOKLET UNTIL ASKED TO DO SO**

Total Questions: 50 | Time: 1 hr.

### Guidelines for the Candidate

1. You will get additional ten minutes to fill up information about yourself on the OMR Sheet, before the start of the exam.
2. Write your **Name, School Code, Class, Section, Roll No.** and **Mobile Number** clearly on the **OMR Sheet** and do not forget to sign it. We will share your marks / result and other information related to SOF exams on your mobile number.
3. The Question Paper comprises four sections:
   **General Awareness** (30 Questions), **Current Affairs** (10 Questions), **Life Skills** (5 Questions) and **Achievers Section** (5 Questions).
   Each question in Achievers Section carries 3 marks, whereas all other questions carry one mark each.
4. All questions are compulsory. There is no negative marking. Use of calculator is not permitted.
5. There is only ONE correct answer. Choose only ONE option for an answer.
6. To mark your choice of answers by darkening the circles on the OMR Sheet, use **HB Pencil** or **Blue / Black ball point pen** only. E.g.
   **Q.10: In which country would you greet people saying 'Ni-hao'?**
   A. Japan B. Korea C. China D. Malaysia
   As the correct answer is option C, you must darken the circle corresponding to option C on the OMR Sheet.

   10. Ⓐ Ⓑ ● Ⓓ
7. Rough work should be done in the blank space provided in this booklet.
8. Return the OMR Sheet to the invigilator at the end of the exam.
9. Please fill in your personal details in the space provided before attempting the paper.

Name:.....

SOF Olympiad Roll No.:..... Contact No.:.....

SCIENCE OLYMPIAD FOUNDATION
Inspiring Young Minds Through Knowledge Olympiads

THE WORLD'S BIGGEST OLYMPIADS

| 25 Years | 91,000+ | 70 | 5.6+ Crores | 7 |
|---|---|---|---|---|
| of trust | Schools | Countries | Assessments | Olympiads |

1. Shoulder blade in the human body is called as _____.
   A. Sternum
   B. Scapula
   C. Clavicle
   D. Patella

2. Which among the following is a bacterial disease?
   A. Measles
   B. Dengue
   C. Typhoid
   D. AIDS

3. Which of the given food items is rich in iron?
   A. 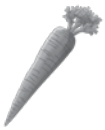
   B. 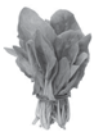
   C. 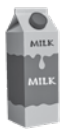

   D. 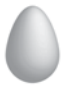

4. Which among the given animals has the largest eyes in the animal kingdom?
   A. Colossal squid
   B. Camel
   C. Grizzly bear
   D. Cheetah

5. Often referred to as 'Red Gold', this is the most expensive spice in the world and it is obtained from the stigma and style of its flower. Identify this spice.
   A. Clove
   B. Cinnamon
   C. Cardamom
   D. Saffron

6. Which of the following plants is commonly found growing well in swampy areas?
   A. Papyrus
   B. Horsetail
   C. Fox sedge
   D. All of these

7. Which animal is the source of shahtoosh wool?
   A. 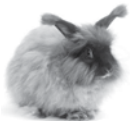
   B. 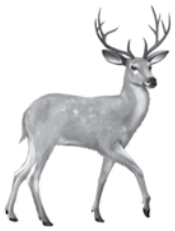
   C. 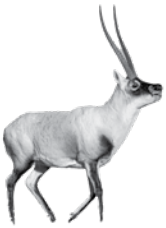
   D. 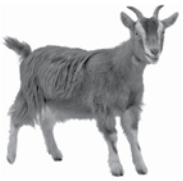

8. What is the approximate length of the Great Wall of China?
   A. 2000 km
   B. 1560 km
   C. 3490 km
   D. 21196 km

9. Lempira is the currency of _____.
   A. Honduras
   B. Ecuador
   C. Brazil
   D. Greece

10. Which calendar is widely used in the modern world?
   A. Saka Calendar
   B. Hebrew Calendar
   C. Gregorian Calendar
   D. Julian Calendar

11. Electrical conductors are materials and substances that allow electricity to pass through them. Which of the following is a good conductor of electricity?
   A. Cloth
   B. Paper
   C. Wood
   D. Silver

12. Who among the following is a famous Indian gymnast?

A. 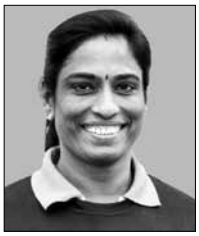
PT Usha

B. 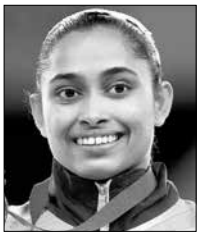
Dipa Karmakar

C. 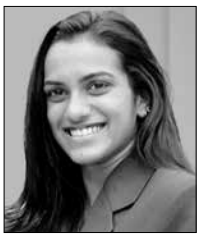
PV Sindhu

D. 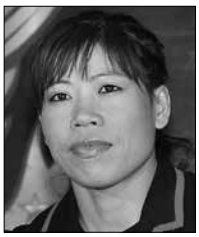
Mary Kom

---

13. Which instrument is used to measure the speed of wind?

A. Hygrometer
B. Odometer
C. Anemometer
D. Voltmeter

---

14. What type of simple machine is a steering wheel?

A. Pulley
B. Lever
C. Wedge
D. Wheel and axle

---

15. The United Nations is an intergovernmental organisation that promotes international co-operation. When did this organisation officially begin?

A. 1945
B. 1947
C. 1930
D. 1927

---

16. Which of the following oceans experiences most of the tsunamis?

A. Indian Ocean
B. Pacific Ocean
C. Atlantic Ocean
D. Arctic Ocean

---

17. Which type of rock is formed due to rearrangement of mineral contents of rocks caused due to intense heat and pressure inside the Earth?

A. Metamorphic
B. Sedimentary
C. Igneous
D. Both B and C

---

18. Select the correct statement.

A. Global warming has led to large scale deforestation.
B. Ozone layer depletion leads to the problem of skin cancer in humans.
C. Tidal energy is a conventional source of energy.
D. All of these

---

19. What is the meaning of the Latin word 'magnum opus'?

A. Controversy
B. Great work
C. Disgusting
D. Good home

---

20. Which of the following books is not authored by Ruskin Bond?

A. The Blue Umbrella
B. The Room on the Roof
C. The Cherry Tree
D. Charlie and the Chocolate Factory

---

21.

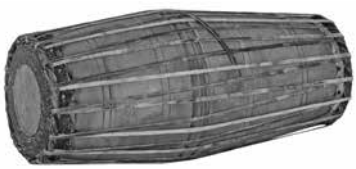

Identify the musical instrument shown in the picture.

A. Tabla
B. Sarangi
C. Mridangam
D. Oud

22. According to Greek mythology, who was the Goddess of wisdom and war?

A. Athena

B. Aphrodite

C. Hera

D. Demeter

---

23. 'Wait on someone hand and foot' means

A. To keep oneself informed and up to date

B. To provide everything that someone needs or wants

C. To accomplish two things with the same effort

D. To give time to something that is not useful.

---

24. Who is the first English language writer to win Jnanpith award?

A. 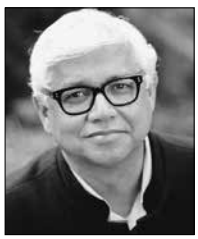
Amitav Ghosh

B. 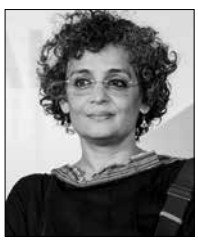
Arundhati Roy

C. 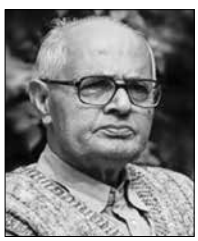
Nilmani Phookan

D. None of these

---

25. Which type of painting style uses cut glasses, valuable or semi precious stones and gold leaves?

A. Madhubani

B. Pattachitra

C. Thanjavur

D. Warli

26. 'Mohiniyattam' is an Indian classical dance form that developed and remained popular in the state of Kerala. What is the meaning of the word, 'Mohiniyattam'?

A. Dance of the enchantress

B. Story teller dance

C. Nature's dance

D. Display of strength

---

27. If in a certain code language, DOCTOR is written as FQEVQT, then how will PATIENT be written in the same code language?

A. VPGKVCR

B. QBUJFOU

C. APTINET

D. RCVKGPV

---

28. Which of the following options shows the estimated difference of the numbers 541689 and 253268, when each number rounded off to the nearest hundreds place?

A. 288500

B. 288421

C. 289000

D. 288400

---

29. Which of the following connection methods requires wires to connect with internet?

A. Dial-up

B. Bluetooth

C. Hotspot

D. Satellite

---

30.

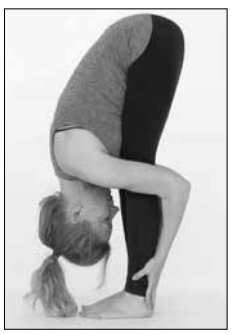

Identify the yogasana shown in the given picture.

A. Halasana

B. Uttanasana

C. Bakasana

D. Ustrasana

31. Who is the current President of Nepal?

A. 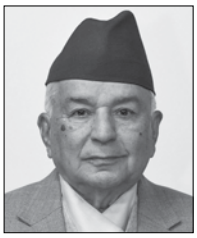
Ramchandra Paudel

B. 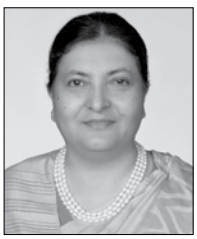
Bidya Devi Bhandari

C. 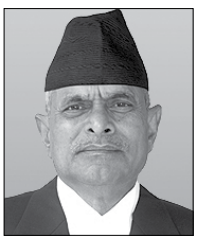
Ram Baran Yadav

D. None of these

32. Which country has won the FIH Men's Hockey World Cup 2023?

A. Germany

B. France

C. India

D. Australia

33. Who among the following is awarded the 'FIFA Men's Player of the Year 2022' award in February 2023?

A. 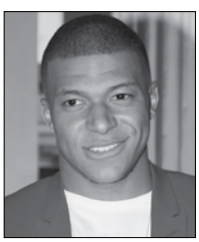
Kylian Mbappé

B. 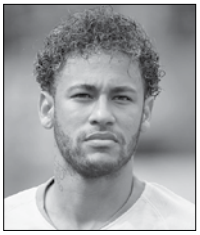
Neymar

C. 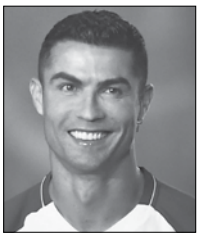
Cristiano Ronaldo

D. 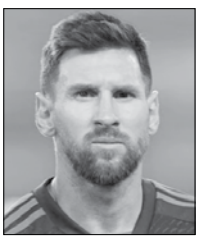
Lionel Messi

34. Who is the current Chief Election Commissioner of India?

A. 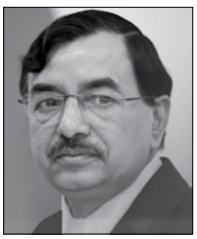
Sushil Chandra

B. 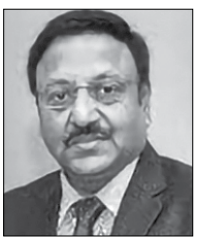
Rajiv Kumar

C. 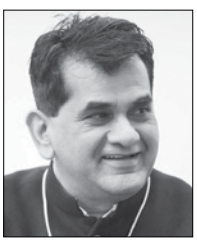
Amitabh Kant

D. None of these

35. President of which country, in March 2023, has banned the use of foreign words in official documents and correspondence?

A. Russia
B. Iran
C. China
D. Japan

36. _____ is the world's first ever radio platform powered by artificial intelligence.

A. ChatGPT
B. RadioGPT
C. AI Chat
D. Radio Chat

37. Which picture won the 'Best Picture' Award at Oscar 2023?

A. Avatar : The Way of Water
B. Everything Everywhere All at Once
C. Elvis
D. Women Talking

38. Which country was the winner of 2023 ICC World Test Championship?

A. India
B. Bangladesh
C. Australia
D. Sri Lanka

39. What is the name of the cyclone that hit India in June 2023?

A. Biparjoy
B. Mandous
C. Sitrang
D. Asani

40. What is the theme for World Water Day 2023?

A. Accelerating Change
B. Groundwater : Making the Invisible Visible
C. Valuing Water
D. Water and Climate Change

## LIFE SKILLS

41. You are a person with _____ who stands by his/her values even when his/her peers put pressure on him/her to do wrong things.

A. Degeneracy
B. Integrity
C. Venality
D. Disgracefulness

42. Which of the following methods of bathing would you promote to help save the environment?

A. Showering for 2 hours daily
B. Using a bucket of water
C. Sitting under the running tap for 30 minutes
D. Showering for 2 hours once a week only

43. 'Drop, Cover and Hold on' rule should be followed in case of a/an _____.

A. Earthquake
B. Volcanic eruption
C. Fire
D. Flood

44. Rima is using the internet on her family's personal computer to complete her research project. She receives a message from an unknown site that she has won a prize of ₹ 51,000. The website is asking for her personal information. What should Rima do?

A. She should immediately provide the information and grab the prize.
B. She should not respond at all and inform her parents as it could be a scam.
C. She should forward the link to her friends also so that they can also get the prize.
D. None of these

45. Which of the following options is true about using a seat belt?

A. It increases the chances of accident.
B. It saves lives and reduces the severity of injuries.
C. It makes travelling uncomfortable.
D. All of these

46. Which of the following cannot be found in the given word grid?

| | | | | | | | | |
|---|---|---|---|---|---|---|---|---|
| D | E | B | E | R | L | I | N | S |
| O | C | U | I | S | T | E | R | C |
| L | E | D | R | C | N | T | A | A |
| M | I | L | E | U | M | T | N | P |
| H | U | M | E | R | U | S | V | U |
| E | L | E | L | V | B | U | R | L |
| M | O | S | C | Y | W | A | H | L |
| O | T | T | A | K | A | P | T | A |
| F | E | M | U | R | O | T | N | U |
| M | E | X | I | C | O | B | R | L |

A. Longest part of small intestine in humans
B. Disease caused by deficiency of vitamin C
C. Strongest bone in human body
D. Movable bone in the skull

47. Select the correct statements.

1. Euro is the official currency of 20 European Union countries.
2. The world's smallest note ever issued was 10-bani bank note of the Ministry of Finance of Romania.
3. The entire Singapore National Anthem is printed in microtext on the back of $ 100 banknote.
4. The $1000 banknote of New Zealand features Sir Edmund Hillary and Tenzing Norgay.

A. 1 and 2 only
B. 3 and 4 only
C. 1, 3 and 4 only
D. 1, 2, 3 and 4

48. Match the columns and select the correct option.

| | **Column I (Book)** | | **Column II (Author)** |
|---|---|---|---|
| P. | The Adventures of Tom Sawyer | 1. | George Orwell |
| Q. | Animal Farm | 2. | Thomas More |
| R. | A Tale of Two Cities | 3. | Mark Twain |
| S. | Utopia | 4. | Charles Dickens |

A. P-3, Q-1, R-4, S-2
B. P-4, Q-3, R-1, S-2
C. P-3, Q-2, R-4, S-1
D. P-4, Q-1, R-2, S-3

49. Select the correct option.

A. Roman numeral for 525 is DCCV.
B. The place value of the digit at thousands place in the number 543160 is 300.
C. The H.C.F. of 52 and 260 is 52.
D. The number of prime factors of 35 is 5.

50. Identify the following:

- It is a type of computer user interface.
- It enables a user to communicate with a computer by means of icons, menus, etc.
- It lets a user to interact with computer through devices such as mouse.

A. CUI
B. GUI
C. CLI
D. Both A and C

SPACE FOR ROUGH WORK

SPACE FOR ROUGH WORK

THE INSTITUTE OF Company Secretaries of India
भारतीय कम्पनी सचिव संस्थान
IN PURSUIT OF PROFESSIONAL EXCELLENCE
Statutory body under an Act of Parliament
PRESENTS

IGKO SOF INTERNATIONAL GENERAL KNOWLEDGE OLYMPIAD
IEO SOF INTERNATIONAL ENGLISH OLYMPIAD
NSO SOF NATIONAL SCIENCE OLYMPIAD
IMO SOF INTERNATIONAL MATHEMATICS OLYMPIAD
NCO SOF NATIONAL CYBER OLYMPIAD
ISSO SOF INTERNATIONAL SOCIAL STUDIES OLYMPIAD
ICO SOF INTERNATIONAL COMMERCE OLYMPIAD

For latest updates & information, please like our Facebook page (www.facebook.com/sofworld) or register on http://www.sofworld.org/subscribe-updates.html
For Level 1 and Level 2 preparation material / free sample papers, please log on to www.mtg.in

SOF SCIENCE OLYMPIAD FOUNDATION

**National Office:** Plot 99, First Floor, Sector 44 Institutional area, Gurugram -122 003 (HR) India
Email: info@sofworld.org | Website: www.sofworld.org
Regd. Office: 406, Taj Apt., Ring Road, New Delhi-110 029
*Note: Please address all communication to the National Office only.*